ADDING WITH PICTURES

ALPHA BRAINS
The Learning Community

Kindergarten Addition Worksheet

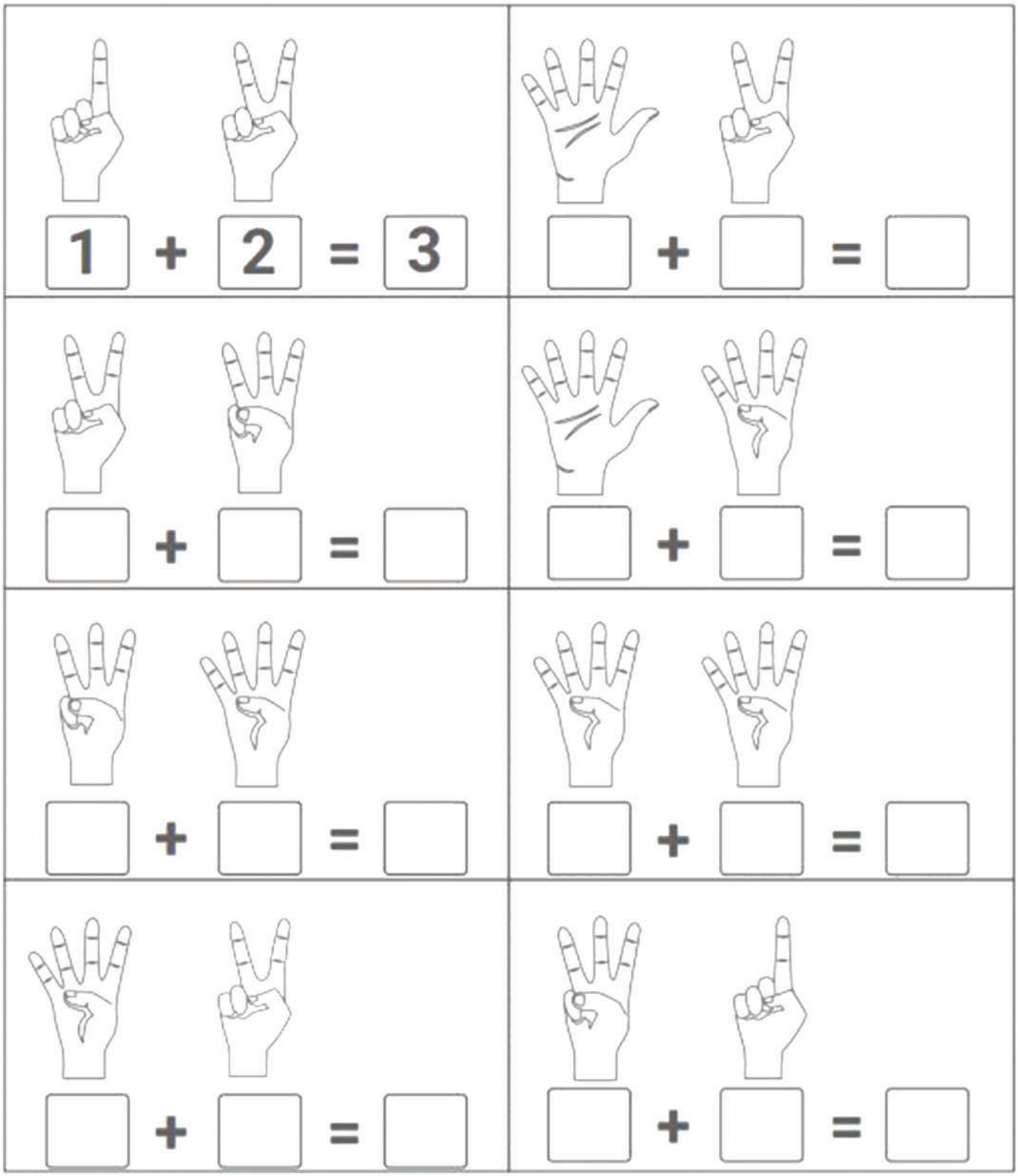

Count the fingers. Write the equation.