SUBTRACT OBJECTS

ALPHA BRAINS
The Learning Community

Kindergarten Subtraction Worksheet

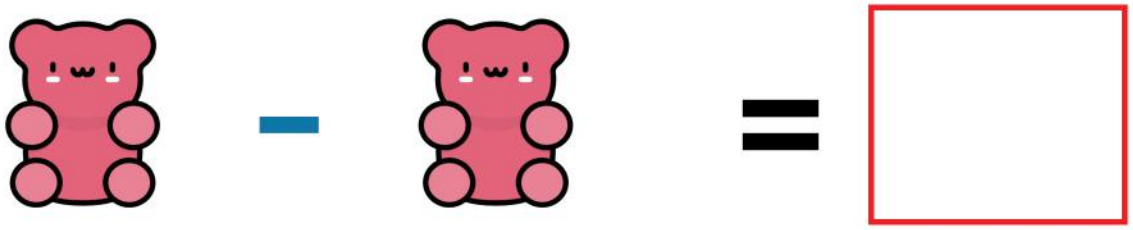

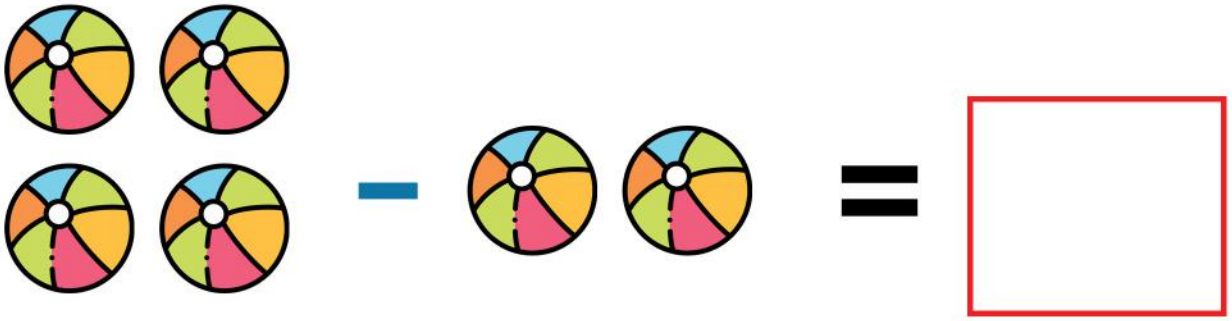

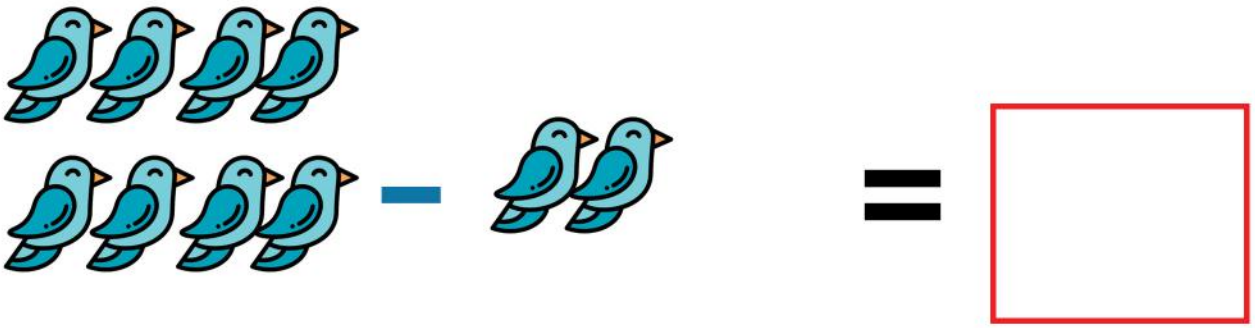

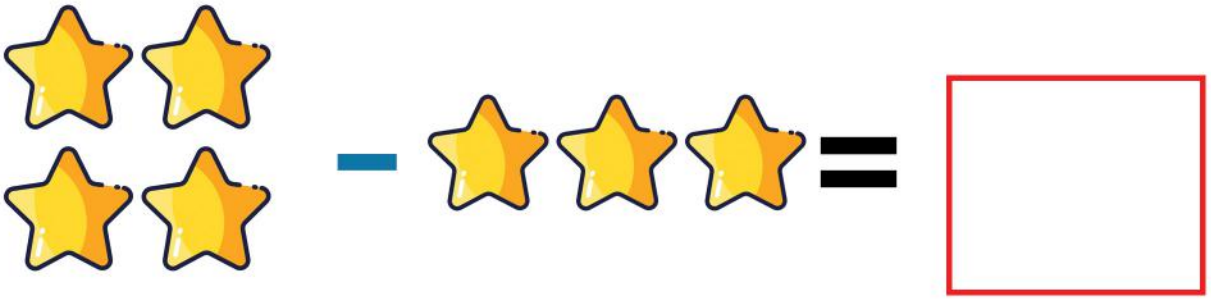

Subtract the equation and write how many are left.