Counting objects (numbers 1-20)

ALPHA BRAINS
The Learning Community

Grade 1 Math Worksheet

Circle the correct number of objects.

Circle 5 Drops.

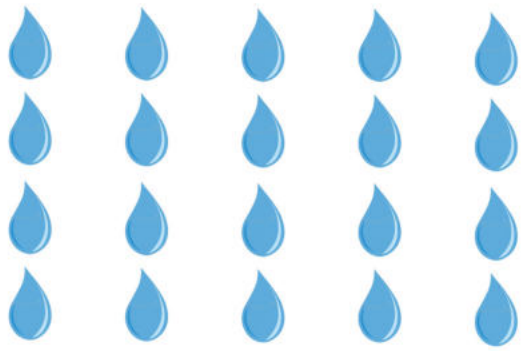

Circle 3 Apples.

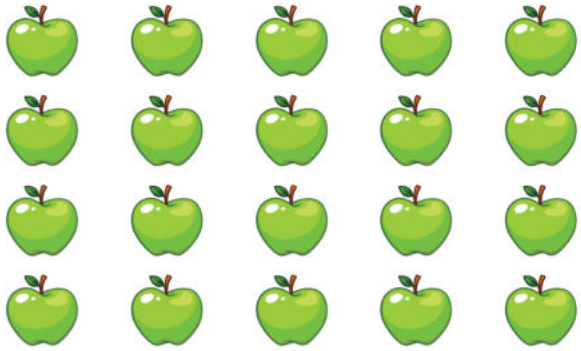

Circle 10 Nuts.

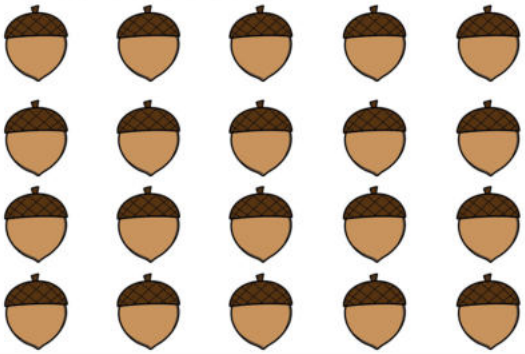

Circle 12 Stars.

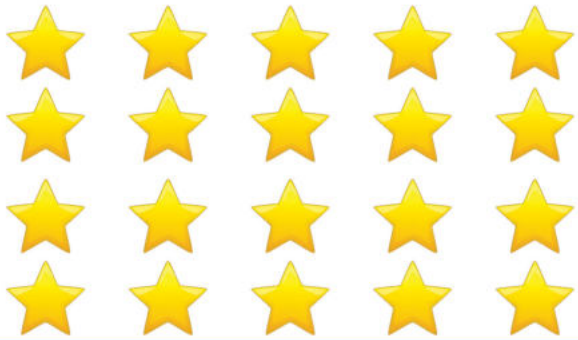

Circle 18 Eggs.

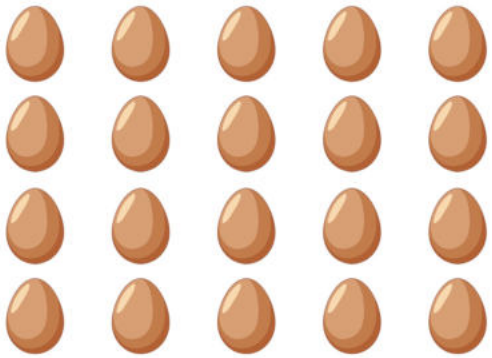

Circle 14 Balls.

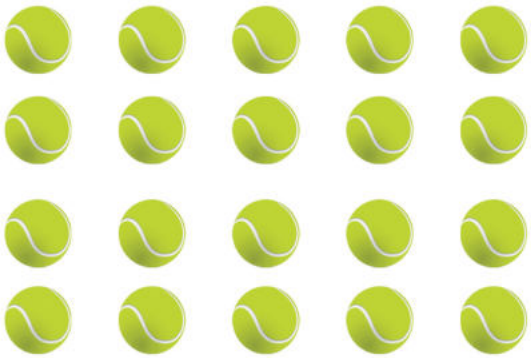