Fractions of a group or set

Grade 1 Math Worksheet

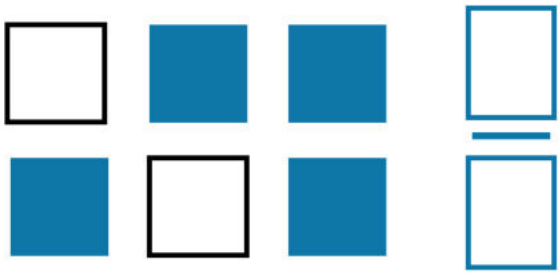

What fraction of the squares are Blue?

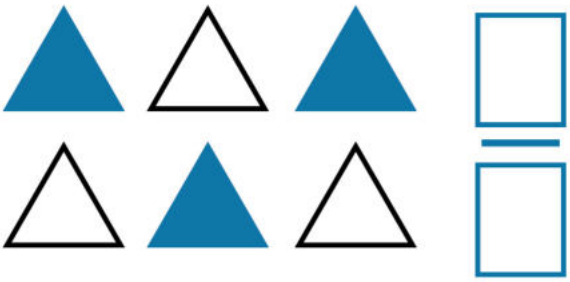

What fraction of the triangles are White?

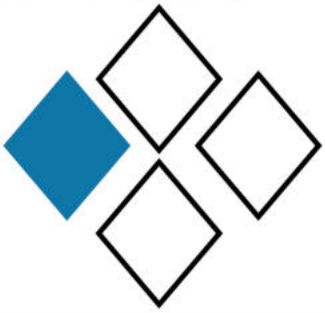

What fraction of the diamonds are White?

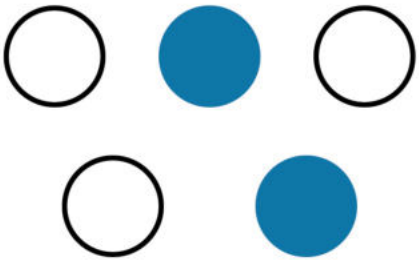

What fraction of the circles are Blue?

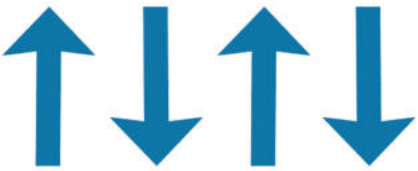

What fraction of the arrows point down?

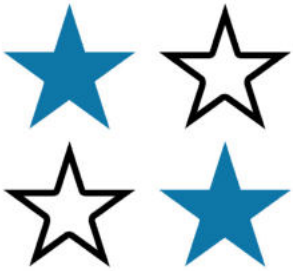

What fraction of the stars are white?