Making ten with ten frames

ALPHA BRAINS
The Learning Community

Grade 1 Math Worksheet

Count the blue and white counters in each frame. Fill in the blanks.

1.

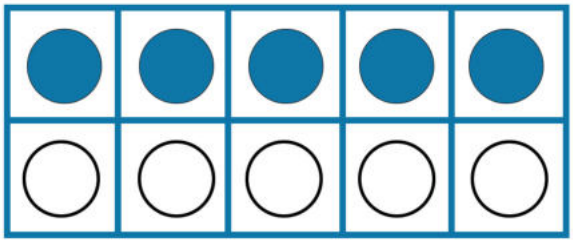

_____+_____= 10

2.

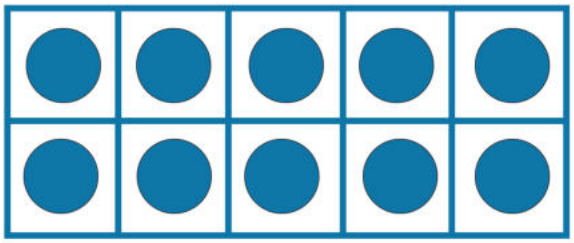

_____+_____= 10

3.

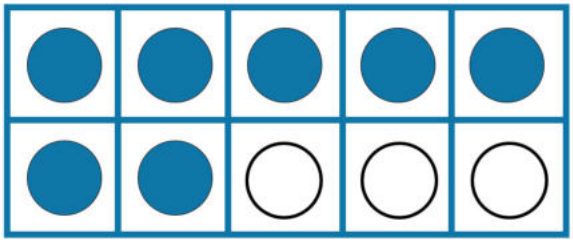

_____+_____= 10

4.

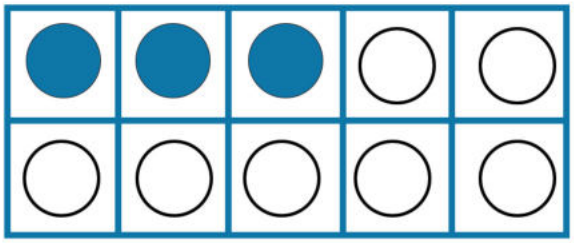

_____+_____= 10

5.

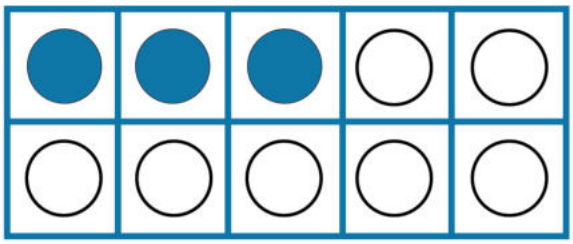

_____+_____= 10

6.

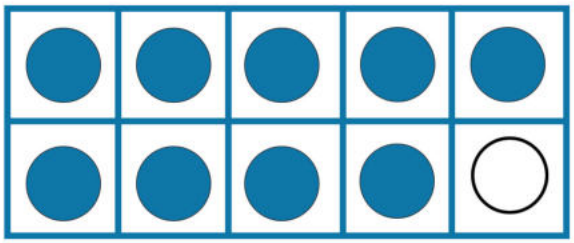

_____+_____= 10

7.

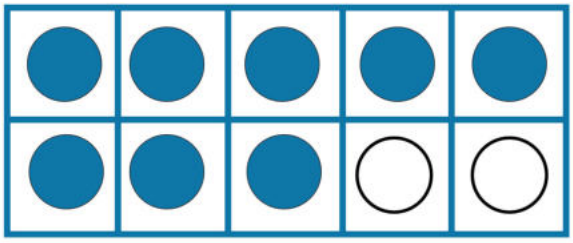

_____+_____= 10

8.

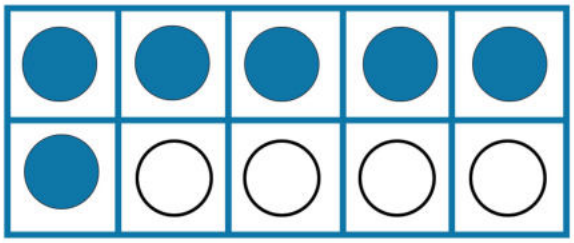

_____+_____= 10