Names of 2D shapes

ALPHA BRAINS
The Learning Community

Grade 1 Math Worksheet

Write the names of the shapes.

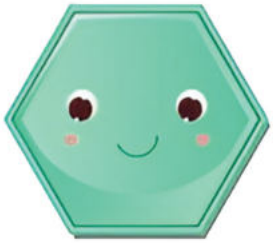 H _____	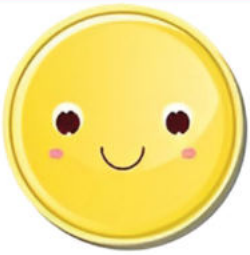 C _____	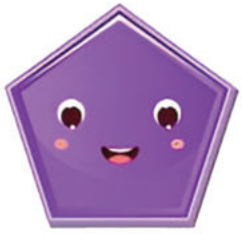 P _____
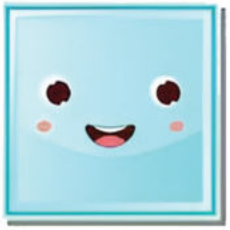 S _____	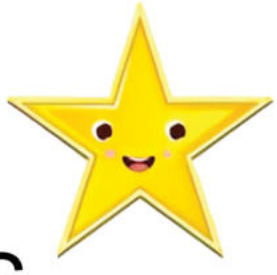 S _____	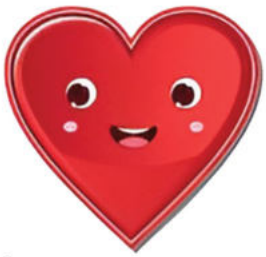 H _____
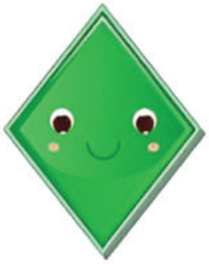 D _____	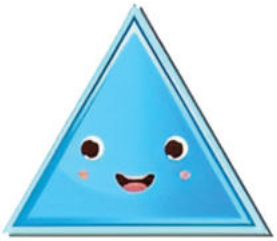 T _____	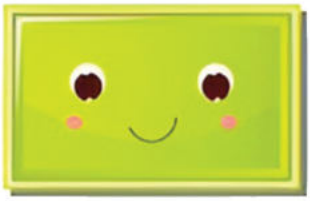 R _____
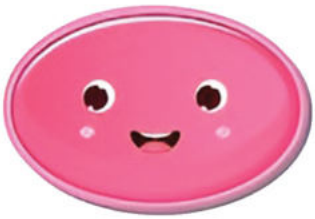 O _____		