# Subtraction sentences and number lines

Grade 1 Math Worksheet

Write the subtraction sentence using the number line.

Example:

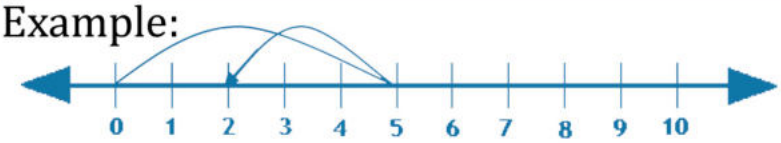


5 - 3 = 2

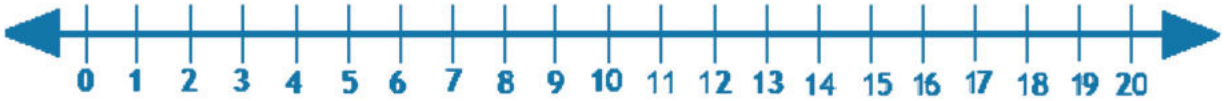


18 - 3 = ☐

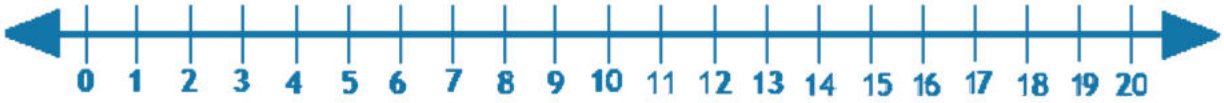


17 -

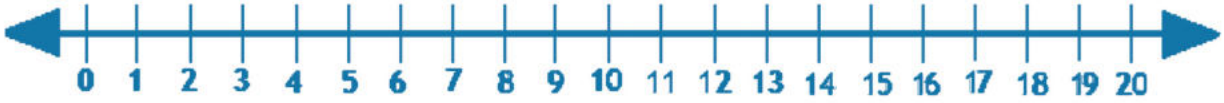

10 = ☐

20 - 8 = ☐