# Longer / Shorter

ALPHA BRAINS
The Learning Community

**Grade 1 Math Worksheet**

Look at the pictures in the boxes. Answer the question by circling the correct picture.

| | |
|---|---|
| Which is longer?<br> 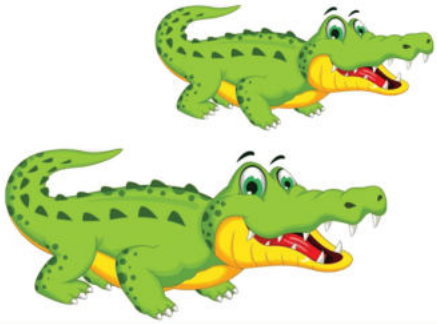 | Which has a longer tail?<br> 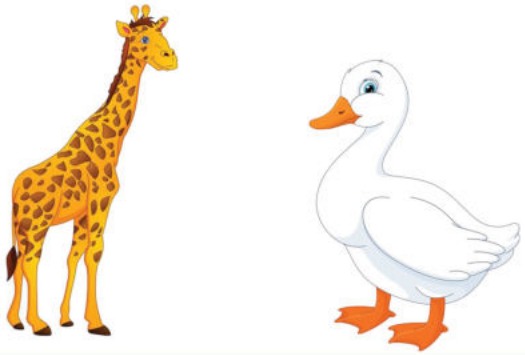 |
| Which has a longer tail?<br> 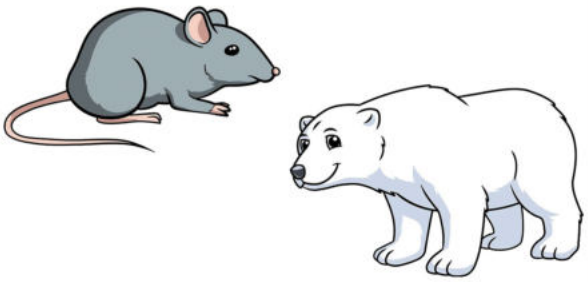 | Which is shorter?<br> 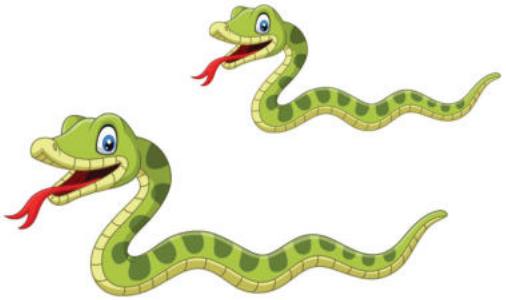 |
| Which has longer legs?<br> 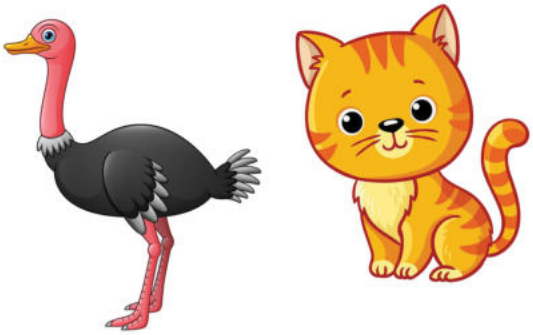 | Which has shorter ears?<br> 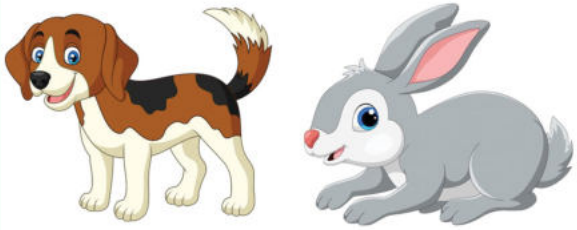 |